# JEE EXPERT

#### **SAMPLE PAPER**

MENTAL ABILITY

Time: 2 Hours

Signature of the Candidate

Going to XII

Maximum Marks : 300

Please read the instructions carefully. You are allotted 5 minutes specifically for this purpose.

#### THE INVIGILATOR INSTRUCTIONS The question paper has 14 printed pages excluding Answer Sheet. Please ensure that the copy of the (i) question paper you have received contains all pages. (ii) The question paper contains 100 questions. Each question carry 3 marks and all the questions are compulsory. There is negative marking. One mark will be deducted for each wrong answer. No mark will be deducted for unattempted question. (iii) Each guestion contains Four alternatives out of which only **ONE** is correct. Indicate the correct answer for each question by filling appropriate bubble in your answer sheet. . ₩ (iv) (v) For rough work, use the space provided in question paper booklet. No extra sheet will be provided for So rough work. 8 (vi) Use of Calculator, Log Table, Slide Rule and Mobile is not allowed. (vii) The answer(s) of the questions must be marked by shading the circles against the question by dark WITHOUT BEING INSTRUCTED TO pencil only. For example if only 'B' choice is correct then, the correct method for filling the bubble is А В С D Ο $\bigcirc$ Ο the wrong method for filling the bubble are C O (a) В $\bigcirc$ В С D (b) Ο $\bigotimes$ $\bigcirc$ В С D (c) A SEAL The answer of the questions in wrong or any other manner will be treated as wrong. Name of the candidate **Regn. Number BREAK THE** I have read all the instructions and I have verified all the information filled shall abide by them. in by the candidate. NOT ..... .....

JEE EXPERT PVT. LTD 16/71-C, NEAR INCOME TAX OFFICE, CIVIL LINES, KANPUR - 208001 Mob. No - 9919447742/43, 9369216022. www.jeeexpert.com

Signature of the invigilator

8

#### SECTION - I

#### Straight Objective Type

This Section contains 100 multiple choice questions numbered 1 to 100. Each question has 4 choices (A), (B), (C) and (D), out of which **ONLY ONE** is correct

**Directions (Q.No.-1 – 3):** In the following questions, some numbers are given in a sequence. Find out the number(s) from the alternatives, which will come in place of the question mark to continue the sequence.

1.	57, 54, 58, 55, 59, 56, 60, ? (A) 64 (C) 58	(B) 63 (D) 57
2.	27, 31, 40, 56, 81, 117, ? (A) 156 (C) 166	(B) 165 (D) 169
3.	55, 168, 57, 120, 60, 80, 62, 48, 65, 24, ?, ? (A)  69, 11 (C)  8, 71	(B) 67, 8 (D) 6, 72

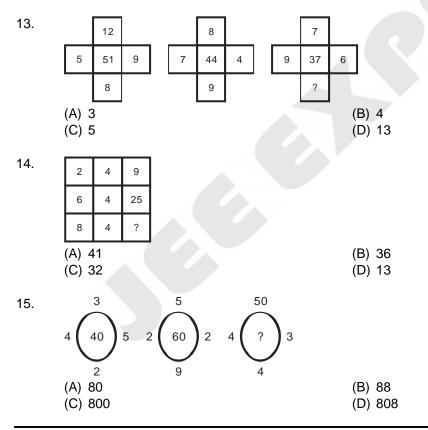
**Directions (Q.No.- 4 – 9):** In the following questions, there is a relationship between the two numbers/letters/figures on the left of the sign (::). The same relationship exists between the two to the right of the sign (::), of which one is missing. Find the missing one from the alternatives.

4.	7:42::9:? (A) 75 (C) 46	(B) 65 (D) 72
5.	8 : 32 : : 12 : ? (A) 52 (C) 72	(B) 68 (D) 75
6.	DGOT : JKUX : : FINP : ? (A) KMTU (C) LMTT	(B) LNTS (D) MNTU
7.	EIKR : HMPX : : GKMT : ? (A) KORY (C) JNSZ	(B) JORZ (D) INQZ
8.	FILP : AEIN : : IKNT : ? (A) CGLR (C) DGKR	(B) EGJR (D) DHLS
9.	ILNT : FHIN : : KOSV : ? (A) IKMN (C) ILNR	(B) HKOQ (D) HKNP

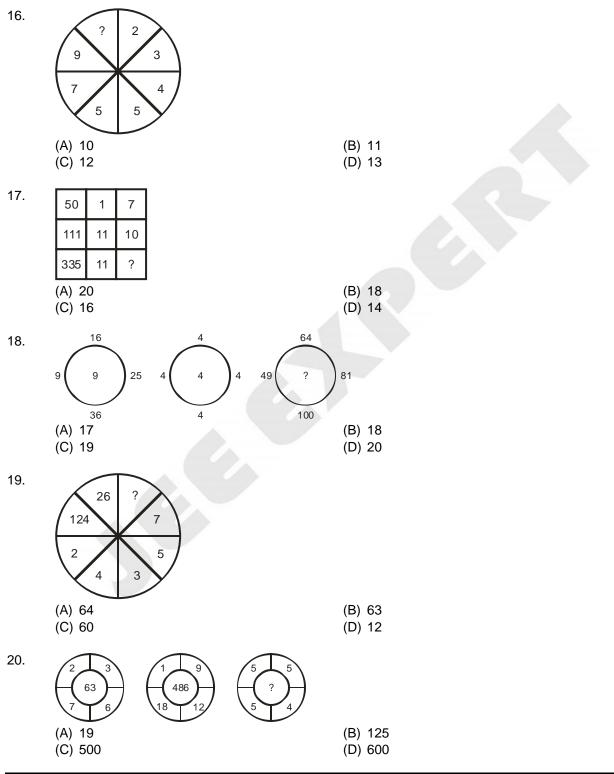
Directions (Q.No.-10 - 12): In these questions, find the wrong entry in the series from the given four alternatives.

10.	1, 3, 7, 15, 27, 63, 127 (A) 7 (C) 27	(B) 15 (D) 63
11.	2, 5, 10, 18, 26, 37 (A) 37 (C) 18	(B) 26 (D) 5
12.	1, 1, 4, 8, 9, 28, 16, 64 (A) 4 (C) 16	(B) 9 (D) 28

**Directions (Q.No.-13 – 15):** In the following questions the cells of a square are filled with numbers with one number missing in a cell. Find from the alternatives the number, which will replace the question mark in the cell.

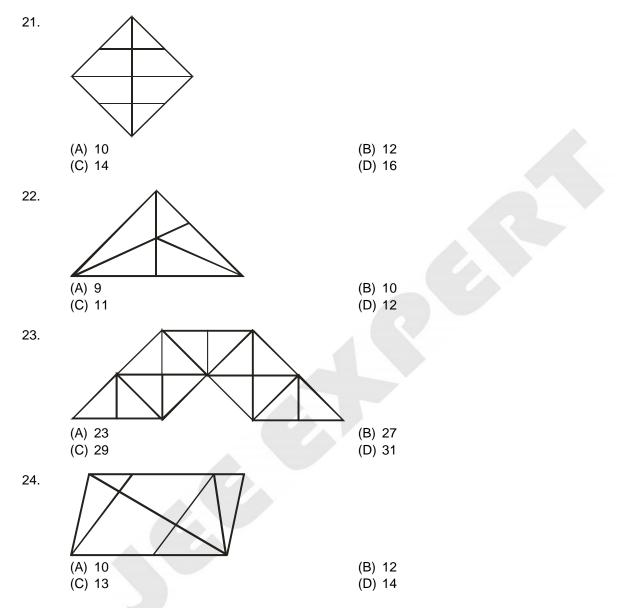


**Directions (Q.No.-16 – 20):** The numbers in each of the following figures follow some rule. Find the missing number-

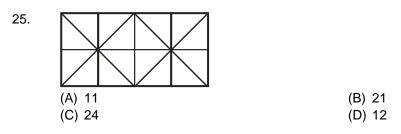


Space for Rough Work

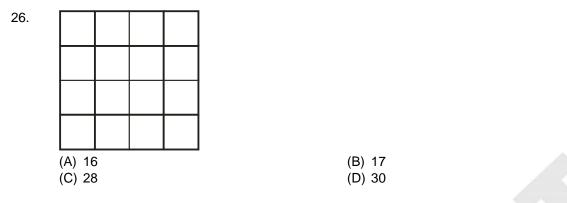
Directions (Q.No.-21 – 24): Find the number of triangles in the given figure.



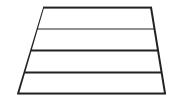
Directions (Q.No.-25 – 26): Find the number of squares in the given figure.



Space for Rough Work



27. Determine the number of trapeziums in the following figures.



(A) 14 (C) 10

- (B) 12 (D) 8
- 28. Tarun walks 14 km towards North, after walking 6 km towards South he walks 6 km towards East. How far is he from his starting point and in which direction/
  - (A) 6 km North-East
- (B) 6 km East
- (C) 10 km North-East

- (D) 10 km West
- 29. Radha walks 10 km to East, then 10 km to South West. She turns again and walks 10 km to North West. In which direction is she from her starting point?

(A) South	(B) North
(C) East	(D) West

Directions (Q.No.-30 – 32): Five police booths A, B, C, D and E are situated in the following manner: A is 1 km East of D, B is 2 km South of E, C is 2 Km South of A, E is 3 km West of D.

30.	Which three police booths are in the same line?		
	(A) ACD	(B) AD	Е
	(C) DEB	(D) DE	С

31. Of the three lying in the straight line which one is in the middle?

	(A) A (C) D	(B) B (D) E
32.	A is how many kms away from E? (A) 2 (C) 4	(B) 3 (D) 5

<ul> <li>34. In a code language COME is written as XLNV and ABLE as ZYOV. How will MOLLY be written in the same code? <ul> <li>(A) NLOBO</li> <li>(B) NLBOO</li> <li>(C) LNOOB</li> </ul> </li> <li>35. If OPFGBCST stands for the NEAR then in the same manner IJVWHI will stand for <ul> <li>(A) HAG</li> <li>(B) HUG</li> <li>(C) HUT</li> <li>(D) KEG</li> </ul> </li> <li>36. In a certain code BEAUTH is coded as 835247, DEVIL as 03916 and ABIDE as 58103. What does '3' stand for? <ul> <li>(A) E</li> <li>(B) D</li> <li>(C) B</li> <li>(D) A</li> </ul> </li> <li>37. In a certain language FOR stands for 'Old is Gold', ROT stands for 'Gold is Pure' and ROM stands for 'Gold is Costly'. How is 'Pure Old Gold is Costly' be written? <ul> <li>(A) TFROM</li> <li>(B) FOTRM</li> <li>(C) FTORM</li> <li>(D) TOMRF</li> </ul> </li> <li>38. In a certain code 415 means 'Milk is hot' 18 means 'Hot soup' and 895 means 'Soup is tasty', what number will indicate the word tasty? <ul> <li>(A) 9</li> <li>(C) 5</li> <li>(D) 4</li> </ul> </li> <li>39. If 8+5 = 6425,9 + 6 = 8136, then 4 + 3 =?</li> <li>(A) 1609</li> <li>(B) 1690</li> </ul>	33.	P, Q, R and S are playing a game of carom. P is facing west. To which direction Q is facing? (A) East (C) North	, R and S, Q are the partners. S is to the right of R who (B) West (D) South
(A) HAG (C) HUT(B) HUG (D) KEG36.In a certain code BEAUTH is coded as $835247$ , DEVIL as 03916 and ABIDE as 58103. What does '3' stand for? (A) E (C) B(A) E (C) B(B) D (D) A37.In a certain language FOR stands for 'Old is Gold', ROT stands for 'Gold is Pure' and ROM stands for 'Gold is Costly'. How is 'Pure Old Gold is Costly' be written? (A) TFROM (C) FTORM38.In a certain code 415 means 'Milk is hot' 18 means 'Hot soup' and 895 means 'Soup is tasty', what number will indicate the word tasty? (A) 9 (C) 539.If $8 + 5 = 6425, 9 + 6 = 8136$ , then $4 + 3 = ?$	34.	same code? (A) NLOBO	(B) NLBOO
stand for?(A) E(B) D(C) B(D) A37.In a certain language FOR stands for 'Old is Gold', ROT stands for 'Gold is Pure' and ROM stands for 'Gold is Costly'. How is 'Pure Old Gold is Costly' be written? (A) TFROM (C) FTORM(B) FOTRM (D) TOMRF38.In a certain code 415 means 'Milk is hot' 18 means 'Hot soup' and 895 means 'Soup is tasty', what number will indicate the word tasty? 	35.	(A) HAG	(B) HUG
'Gold is Costly'. How is 'Pure Old Gold is Costly' be written?(A) TFROM(B) FOTRM(C) FTORM(D) TOMRF38.In a certain code 415 means 'Milk is hot' 18 means 'Hot soup' and 895 means 'Soup is tasty', what number will indicate the word tasty?(A) 9(B) 8(C) 5(D) 439.If $8 \div 5 = 6425, 9 \div 6 = 8136$ , then $4 \div 3 = ?$	36.	stand for? (A) E	(B) D
number will indicate the word tasty?       (A) 9       (B) 8         (C) 5       (D) 4         39.       If $8 \div 5 = 6425, 9 \div 6 = 8136$ , then $4 \div 3 = ?$	37.	'Gold is Costly'. How is 'Pure Old Gold is Costl (A) TFROM	y' be written? (B) FOTRM
	38.	number will indicate the word tasty? (A) 9	(B) 8
(C) 4381 (D) 4421 <b>Directions (Q.No40 – 42):</b> A. B. C. D and E are standing in a row. On one end of the row 'D' and on the		(A) 1609 (C) 4381	

**Directions (Q.No.-40 – 42):** A, B, C, D and E are standing in a row. On one end of the row 'D' and on the other is 'C'. B is to the right of E. A is to the left of C. E is in between D and B.

40.	Who is in the centre of the row? (A) E (C) B	(B) D (D) A
41.	A is standing between (A) B and D (C) C and E	(B) E and B (D) B and C
42.	Who is to the right of B? (A) A (C) D	(B) C (D) E

**Directions (Q.No.-43 – 44):** Five books are placed on the table. Hindi book is placed above the English book and Mathematics book is placed below the science book. English book is above the science book and Drawing book is below the Mathematics book.

43. The book between the Hindi and Science books is (A) Drawing (B) Mathematics (C) English (D) None of these 44. Which book is at the bottom? (A) Hindi (B) Drawing (D) Mathematics (C) Science Rajesh ranked 8<sup>th</sup> from the top and 28<sup>th</sup> from the bottom in a class. How many students are there in 45. the class? (A) 33 (B) 34 (C) 35 (D) 36 46. A is the father of B, C is the brother of A. E is the sister of B. D is the father of C. Now the relation from E to C (A) Nephew (B) Niece (D) Daughter (C) Son 47. A man said to a lady "Ram's mother is the only daughter of your father". How is the lady related to Ram? (A) Daughter (B) Sister (C) Wife (D) Mother Rajiv is the brother of Atul. Sonia is the sister of Sunil. Atul is the son of Sonia. How is Rajiv related to 48. Sunil? (A) Nephew (B) Son (C) Brother (D) Father 49. A is mother of D and sister of B. B has a daughter C who is married to F. G is the husband of A. How is G related to D? (A) Husband (B) Son (C) Father (D) Uncle

**Directions (Q.No.-50 – 53):** To answer these questions use the information given below. In a group of five persons A, B, C, D and E, there is a professor, a business man and an artist. A, D are ladies who are unmarried and do not work. Of the married couple in the group E is the husband. B is the brother of A and is neither a business man nor an artist.

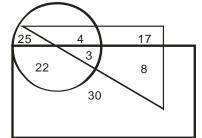
50.	Who is the professor? (A) A (C) C	(B) B (D) D
51.	Who is an artist? (A) A (C) C	(B) B (D) E

	52.	Who is the wife of E	?
--	-----	----------------------	---

(A) A	(B) B
(C) C	(D) D

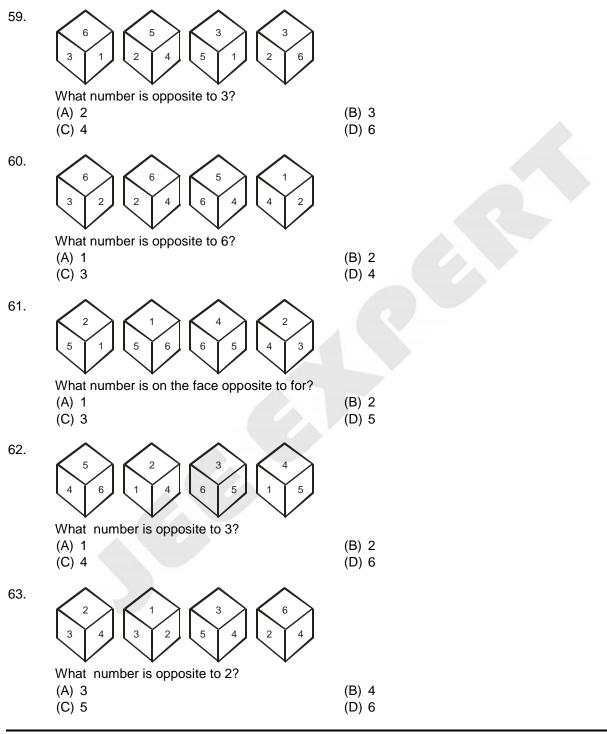
- 53. Which of the following group include all the men?
  - (A) BE (B) AB
  - (C) BC (D) AE

**Directions (Q.No.-54 – 58):** From the following figure, answer the questions given below in which triangle represents doctor, circle represents players and rectangle represents artists.

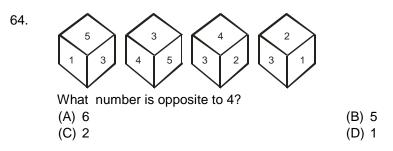


54.	How many doctors are players and artists both? (A) 3 (C) 22	(B)	8 30
55.	How many artists are players? (A) 5 (C) 22		16 30
56.	How many doctors are neither artists nor players		10
	(A) 5 (C) 17	• •	10 30
57.	How many players are neither doctors nor artists	s?	
	(A) 25		17
	(C) 10	(D)	5
58.	How many artists are neither player nor doctor?		
	(A) 10	(B)	17
	(C) 30	(D)	38

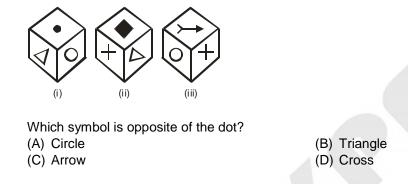
Directions (Q.No.-59 – 64): A die is thrown 4 times and its four different positions are given in the figures.



Space for Rough Work



**Directions (Q.No.-65 – 67):** A cube has six different symbols drawn over its six faces. The symbols are dot, circle, triangle, square, cross and arrow. Three different positions of the cubes are shown in figure (i), (ii) and (iii).



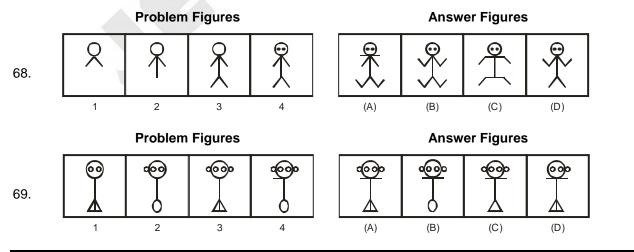
- 66. Which symbol is opposite of the arrow?
  - (A) Circle
  - (C) Dot

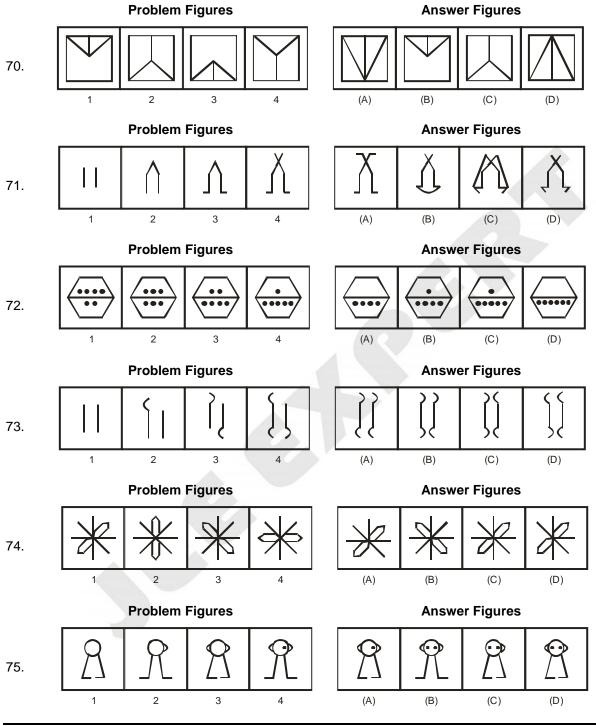
65.

- (B) Triangle(D) Cross
- 67. What symbol occurs at the bottom of figure (ii)?
  - (A) Arrow
  - (C) Circle

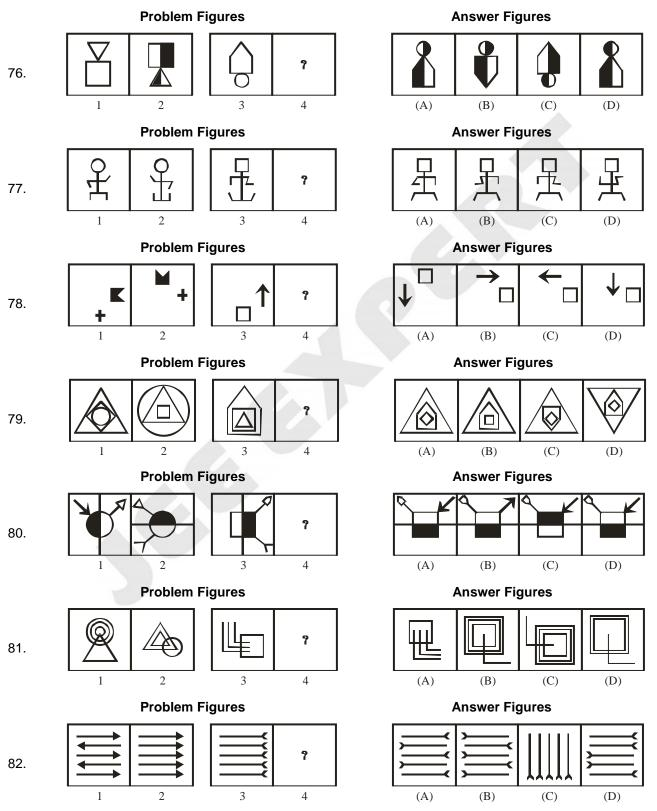
- (B) Triangle
- (D) Dot

**Directions (Q.No.-68 – 75):** Find out which one of the answer figure would occupy the next position in the problem figures, if they continue change in same order.

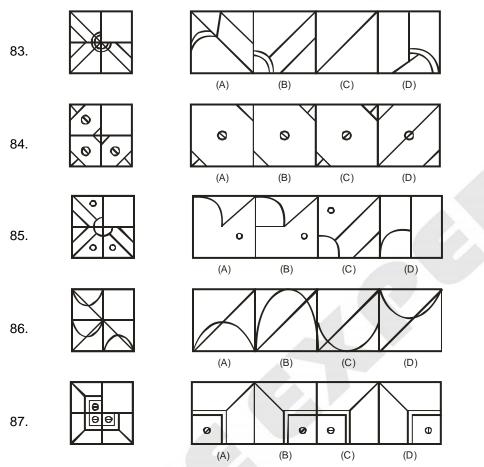




**Directions (Q.No.-76 – 82):** The first unit contains two figures and the second unit contains one figures and a question mark. Find out which one of the answer figure should go in place of the question mark?



**Directions (Q.No.-83 – 87):** In each of the following questions a design/pattern is given. One segment is missing from the design. Select the alternative which will complete the design when placed on the missing area.



**Directions (Q.No.-88 – 92):** In each of the following questions a related pair of words is followed by four numbered pairs of words. Select the pair that has a relationship similar to that in the original pair.

88.	Effort : Success : : ? (A) Play : Cricket (C) Climb : Mountain	(B) Healthy : Vitamin (D) Reading : Knowledge
89.	Earth : Moon : : ? (A) Asia : India (C) Sun : Venus	(B) Ship : Boat (D) School : Classroom
90.	Visitor : Welcome : : ? (A) Warrior : Conquer (C) Hungry : Beggar	(B) Worship : God (D) Criminal : Prosecute
91.	Fan : Sweat : : ? (A) Air : Fire (C) Cloud : Drought	(B) Smoke : Water (D) Candle : Darkness

Space for Rough Work

- 92. Tide : Moon : : ?
  - (A) Waves : Sea
  - (C) Anger : Weep

- (B) Storm : Wind
- (D) Happiness : Misfortune

**Directions (Q.No.-93 – 97):** In each questions below are given two statements followed by two conclusions numbered I and II. Decide which of the given conclusions logically follows from the two given statements disregarding commonly known facts. Give answer (A) if only conclusion I follows (B) if only conclusion II follows (C) if either I or II follows and (D) if neither I nor II follows

- 93. Statements: Some chairs are rabbits. Table is a chair.
   Conclusion I. Some rabbits are chair.
   Conclusion II. Table is not a rabbit.
- 94. **Statements:** All questions are answers. **Conclusion I.** Some problems are questions. **Conclusion II.** Some answers are questions.
- Statements: Some shoes are shirts. All shirts are caps.
   Conclusion I. Some shoes are caps.
   Conclusion II. Some shoes are not shirts.
- 96. Statements: All plants are flowers. Some flowers are pens.
   Conclusion I. All plants are pens.
   Conclusion II. Some plants are pens.
- 97. Statements: All helicopters are buses. All buses are cars. Conclusion I. All buses are helicopters. Conclusion II. All helicopters are cars.
- 98. In a certain series given below, count each 5 which is not immediately preceded by 3 but is immediately followed by 7. How many such 5's are there? 15735747372565857456557157755

(A) 1		 -	(B) 2
(C) 3			(D) 4

99. How many 5's are there in the following number series which are either preceded by 6 or followed by 7?

(B) 2 (D) 4

3 1 2 4 5 6 7 5 6 5 7 2 4 7 5 6 6 5 7 5 (A) 1 (C) 3

How many 9's are followed by 6 as well as preceded by 6, in the following number series?
 6 6 9 6 9 9 9 6 6 6 9 6 6 9 9 6 6 9 9 6 6 9 9 6 6 9
 (A) 3
 (B) 4
 (C) 5
 (D) 6

## JEE EXPERT

### Going - XII (MAT)[20.01.2019] ANSWERS

(MAT)[20.01.2019] ANSWERS									
1.	D	2.	С	3.	в	4.	D		
5.	С	6.	С	7.	в	8.	С		
9.	D	10.	С	11.	с	12.	D		
13.	D	14.	В	15.	c	16.	В		
17.	В	18.	Α	19.	в	20.	В		
21.	С	22.	D	23.	С	24.	В		
25.	D	26.	D	27.	С	28.	С		
29.	D	30.	в	31.	С	32.	С		
33.	С	34.	D	35.	В	36.	Α		
37.	Α	38.	Α	39.	Α	40.	С		
41.	D	42.	Α	43.	С	44.	В		
45.	С	46.	В	47.	D	48.	Α		
49.	С	50.	В	51.	D	52.	С		
53.	Α	54.	Α	55.	С	56.	С		
57.	Α	58.	С	59.	С	60.	Α		
61.	Α	62.	С	63.	С	64.	D		
65.	D	66.	В	67.	С	68.	D		
69.	Α	70.	В	71.	Α	72.	D		
73.	С	74.	С	75.	D	76.	В		
77.	D	78.	С	79.	Α	80.	D		
81.	D	82.	Α	83.	В	84.	В		
85.	С	86.	Α	87.	С	88.	D		
89.	С	90.	D	91.	D	92.	В		
93.	Α	94.	В	95.	С	96.	D		
97.	В	98.	D	99.	В	100.	Α		